Cambridge International Examinations
Cambridge International General Certificate of Secondary Education

CO-ORDINATED SCIENCES **0654/12**

Paper 1 Multiple Choice **October/November 2016**

45 minutes

Additional Materials: Multiple Choice Answer Sheet
Soft clean eraser
Soft pencil (type B or HB is recommended)

READ THESE INSTRUCTIONS FIRST

Write in soft pencil.
Do not use staples, paper clips, glue or correction fluid.
Write your name, Centre number and candidate number on the Answer Sheet in the spaces provided unless this has been done for you.
DO **NOT** WRITE IN ANY BARCODES.

There are **forty** questions on this paper. Answer **all** questions. For each question there are four possible answers **A**, **B**, **C** and **D**.
Choose the **one** you consider correct and record your choice in **soft pencil** on the separate Answer Sheet.

Read the instructions on the Answer Sheet very carefully.

Each correct answer will score one mark. A mark will not be deducted for a wrong answer.
Any rough working should be done in this booklet.
A copy of the Periodic Table is printed on page **20**.
Electronic calculators may be used.

This document consists of **17** printed pages and **3** blank pages.

IB16 11_0654_12/5RP
© UCLES 2016

CAMBRIDGE
International Examinations

[Turn over

https://xtremepape.rs/

1 What is respiration?

A breakdown of food by enzymes in the alimentary canal

B breathing to supply oxygen to cells

C release of carbon dioxide from cells

D release of energy for body activities

2 In some animals, their internal temperature varies with that of their surroundings.

Why does the metabolic activity of these animals slow down when it is cold?

A Enzyme activity is slow.

B Heart rate drops.

C The blood freezes.

D The absorption of food is slow.

3 What are the products when oil is digested?

A amino acids and glycerol

B fats and amino acids

C fatty acids and glycerol

D fatty acids and sugars

4 Why is calcium needed in the diet?

A to make carbohydrates

B to make teeth

C to make enzymes

D to make protein

© UCLES 2016

https://xtremepape.rs/

5

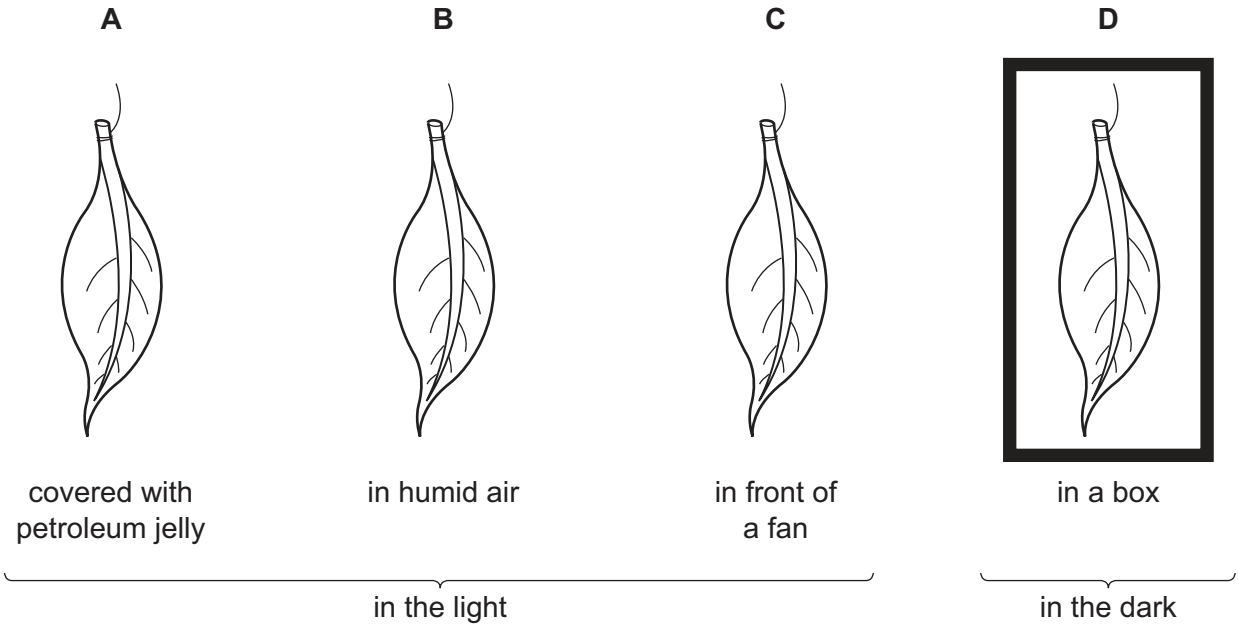

Four leaves of similar size are taken from the same tree and weighed. Each is then treated as shown.

Which leaf loses mass fastest?

6

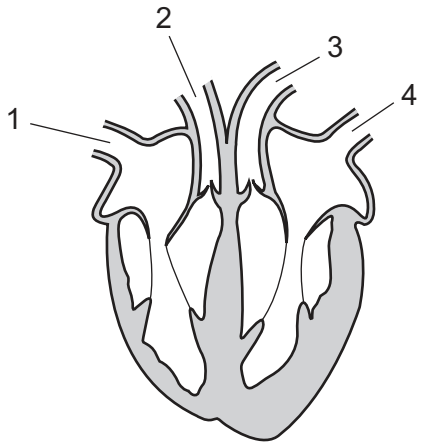

The diagram shows a section through the human heart.

Which two blood vessels are arteries?

A 1 and 2 **B** 2 and 3 **C** 3 and 4 **D** 4 and 1

https://xtremepape.rs/

7

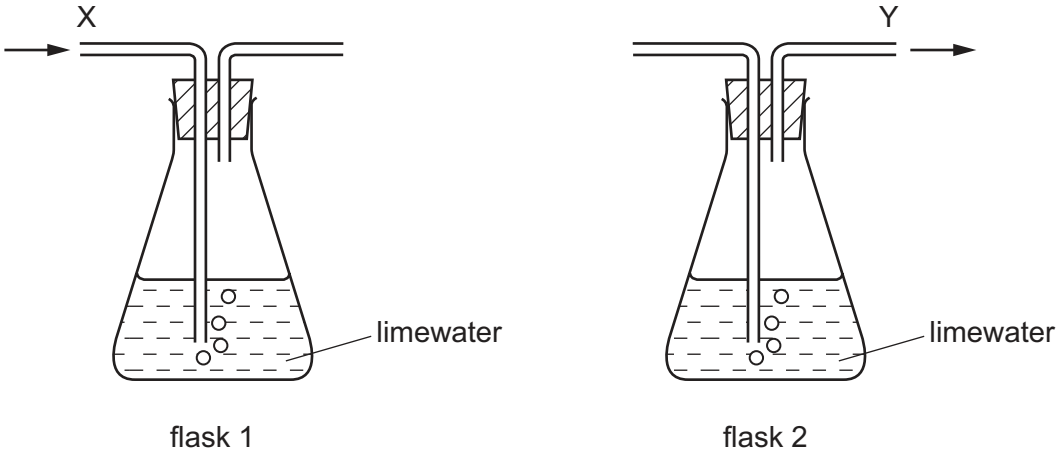

Two flasks are set up as shown. A student breathes out through tube X of flask 1. Another student breathes in through tube Y of flask 2.

The students obtain different results.

Which process in the student's body causes this?

A absorption

B assimilation

C digestion

D respiration

8

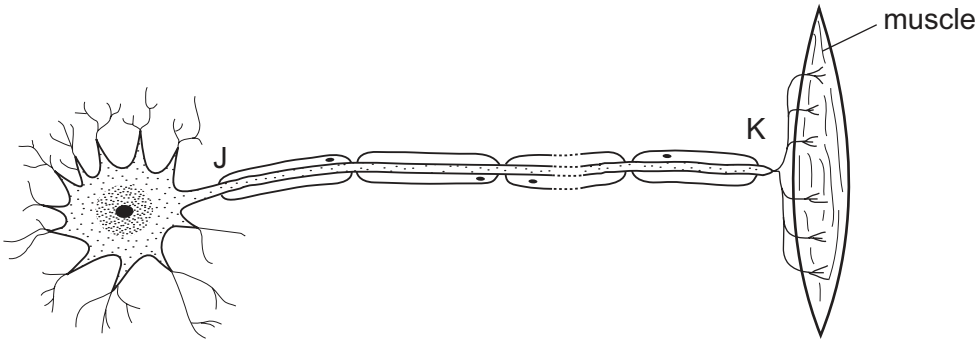

The diagram shows a neurone and associated structures.

What type of neurone is shown and in which direction do impulses travel?

	type of neurone	direction of impulse
A	motor	J to K
B	motor	K to J
C	sensory	J to K
D	sensory	K to J

https://xtremepape.rs/

9 What are the effects of adrenaline?

	blood glucose concentration	pulse rate
A	decreases	decreases
B	decreases	increases
C	increases	decreases
D	increases	increases

10 How many chromosomes are there in a zygote of an animal?

A half as many as in the egg

B same number as in the egg

C same number as in the sperm

D twice as many as in the sperm

11 Which structure protects a flower when it is in bud?

A petal

B sepal

C stamen

D stigma

12 The diagram shows a food chain.

Which organisms pass the greatest amount of energy along the food chain?

A		**B**		**C**		**D**
shrubs	→	insects	→	birds	→	mammals

13 What is an undesirable effect of deforestation?

A It increases the oxygen concentration of the atmosphere.

B It leads to erosion and loss of soil.

C It makes land available for agriculture.

D It pollutes the air with methane.

https://xtremepape.rs/

14

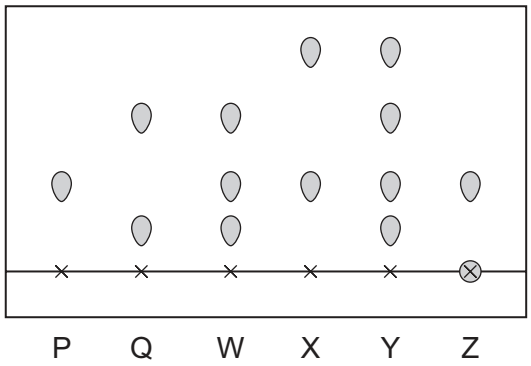

Which dye, W, X, Y or Z, is a mixture of **only** dyes P and Q?

A W **B** X **C** Y **D** Z

15 Which process is **not** a chemical change?

A the distillation of petroleum

B the electrolysis of molten lead bromide

C the rusting of iron

D the thermal decomposition of calcium carbonate

16

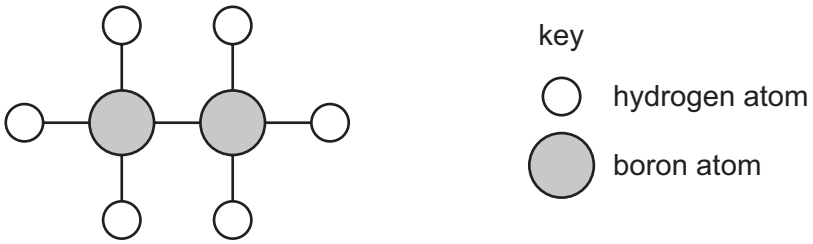

A model of a molecule is shown.

Which row shows the formula of this molecule and describes the type of bonding between the atoms?

	formula	bonding
A	$2BH_3$	covalent
B	$2BH_3$	ionic
C	B_2H_6	covalent
D	B_2H_6	ionic

https://xtremepape.rs/

17 Which row describes the observations at the inert electrodes during the electrolysis of aqueous copper chloride?

	at the positive electrode	at the negative electrode
A	a colourless gas is given off	a pink solid appears
B	a pale green gas is given off	a pink solid appears
C	a pink solid appears	a colourless gas is given off
D	a pink solid appears	a pale green gas is given off

18 Which type of reaction and which temperature change take place when an acid reacts with an alkali?

	type of reaction	temperature change
A	endothermic	decrease
B	endothermic	increase
C	exothermic	decrease
D	exothermic	increase

https://xtremepape.rs/

19 Solid calcium carbonate reacts with dilute hydrochloric acid to produce aqueous calcium chloride, carbon dioxide and water.

Which apparatus can be used with a stopwatch to measure the speed of this reaction?

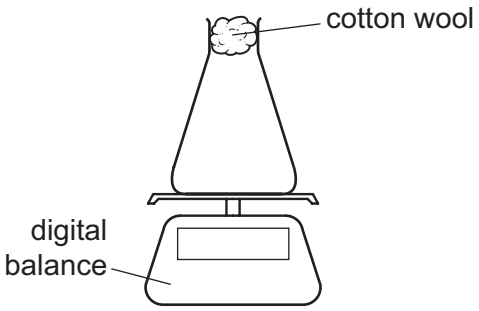

1

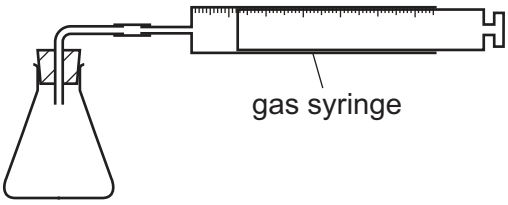

2

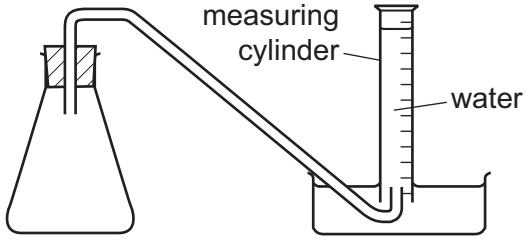

3

A 1, 2 and 3 **B** 1 and 2 only **C** 1 and 3 only **D** 2 and 3 only

20 Copper sulfate is made when copper carbonate is added to dilute sulfuric acid.

The copper carbonate is added until no more carbon dioxide is given off.

The mixture is .....1..... to remove excess copper carbonate.

The resulting solution is then .....2..... to decrease the volume.

This solution is then .....3..... to allow the formation of pure copper sulfate crystals.

Which words complete gaps 1, 2 and 3?

	1	2	3
A	boiled	heated	left to cool
B	filtered	cooled	left to cool
C	filtered	heated	evaporated to dryness
D	filtered	heated	left to cool

https://xtremepape.rs/

21 In which experiment does limewater become milky?

A

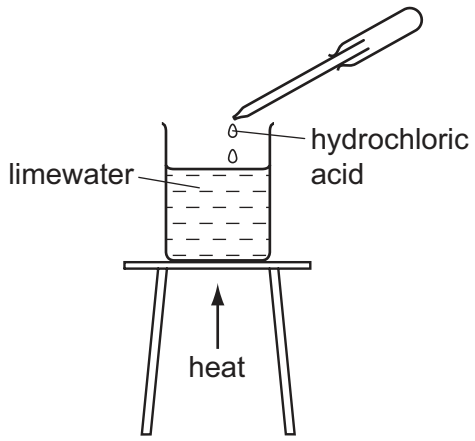

B

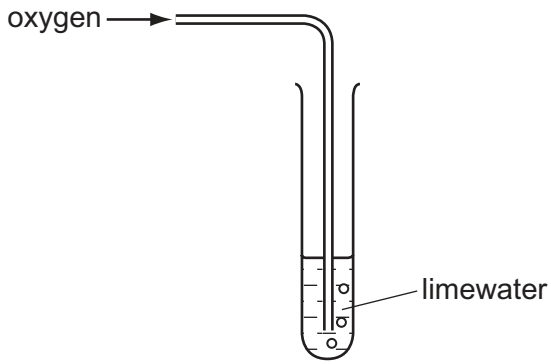

C

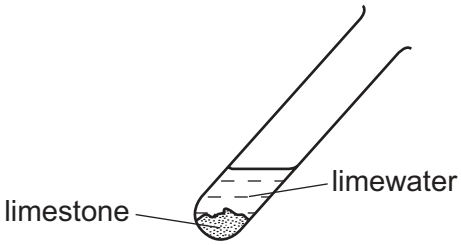

D

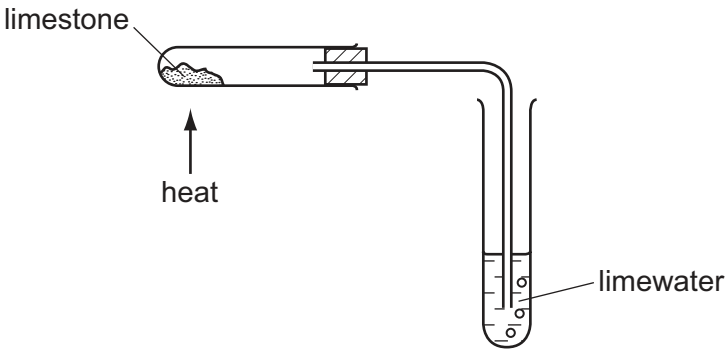

22 Which statement about lithium, sodium and potassium is **not** correct?

A They are in the same group of the Periodic Table.

B They are in the same period of the Periodic Table.

C They float on water.

D They react with water to give a flammable gas.

https://xtremepape.rs/

23 The properties of some substances are listed.

1 act as catalysts

2 have high melting points

3 form acidic oxides

4 form coloured compounds

What are the properties of transition metals?

A 1, 2 and 3 **B** 1, 2 and 4 **C** 1, 3 and 4 **D** 2, 3 and 4

24 Five metals are reacted with cold water and with dilute hydrochloric acid.

Some of the results are shown.

	cold water	dilute hydrochloric acid
calcium	rapid reaction	
copper		no observable change
iron		a few bubbles of gas
magnesium	a few bubbles of gas	many bubbles of gas
sodium	violent reaction	

What is the order of reactivity, from most to least reactive?

A copper → calcium → magnesium → iron → sodium

B copper → iron → magnesium → calcium → sodium

C sodium → calcium → magnesium → iron → copper

D sodium → iron → magnesium → calcium → copper

25 Which conditions are required for rusting?

A air only

B air and water

C salt and water

D water only

26 What is used to reduce the acidity of soil?

A fertiliser

B lime

C magnesium ions

D sand

https://xtremepape.rs/

27 Poly(ethene) is made from ethene by the process of addition polymerisation.

Which word describes ethene in this process?

A fuel

B monomer

C polymer

D solvent

28

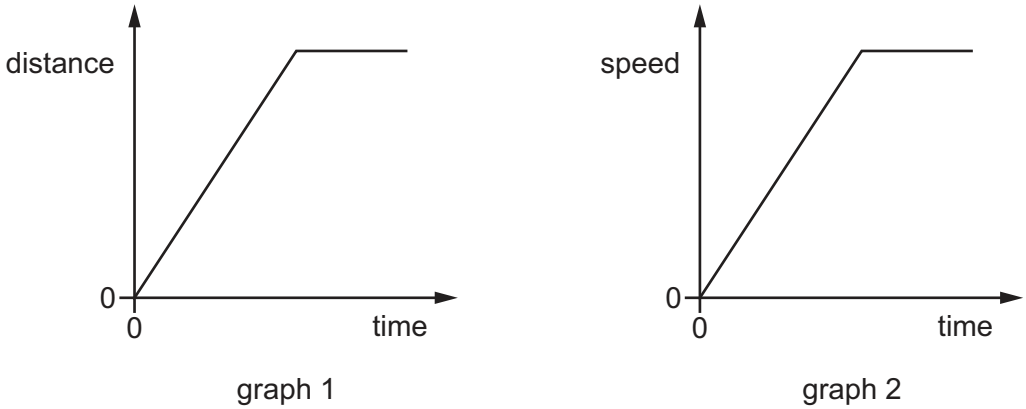

The diagram shows two graphs. Graph 1 is a distance / time graph. Graph 2 is a speed / time graph.

Which graphs represent a car that accelerates and then travels at a constant speed?

A graph 1 and graph 2

B graph 1 only

C graph 2 only

D neither graph 1 nor graph 2

https://xtremepape.rs/

29

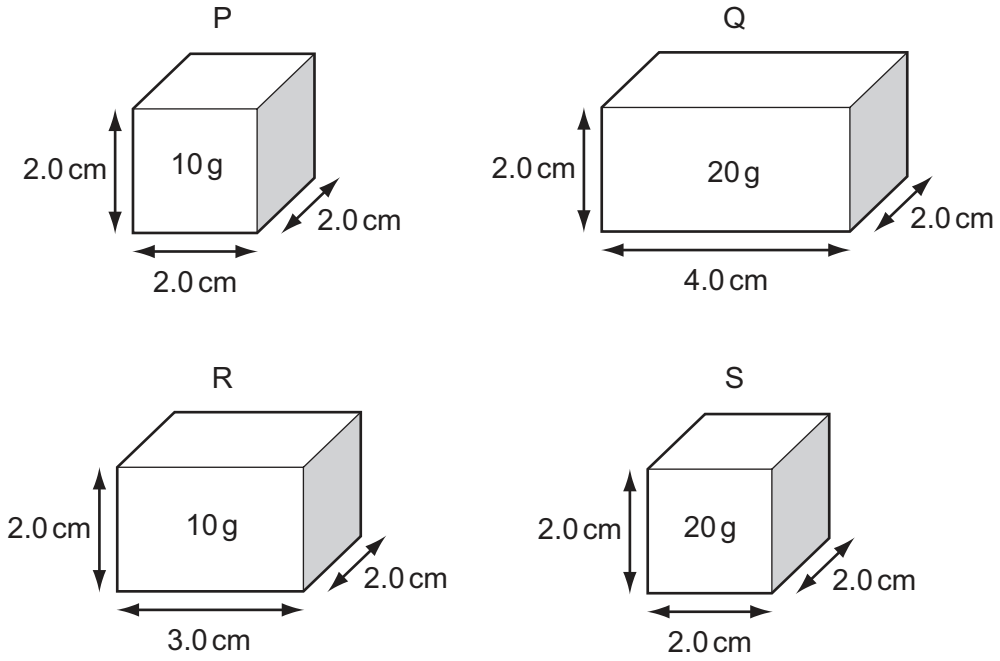

Four rectangular blocks P, Q, R and S are shown. Each block is labelled with its dimensions and its mass.

Which two blocks have the same density?

A P and Q **B** P and R **C** Q and R **D** R and S

30 Which energy source is renewable?

A coal

B natural gas

C nuclear fission

D wind

31 When a liquid evaporates, molecules escape from the surface.

Which row shows which molecules escape and the average energy of the remaining molecules?

	molecules escaping	average energy of remaining molecules
A	the less energetic molecules	decreases
B	the less energetic molecules	stays the same
C	the more energetic molecules	decreases
D	the more energetic molecules	stays the same

https://xtremepape.rs/

32

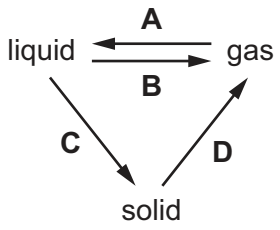

Which labelled arrow on the diagram represents condensation?

33 How is thermal energy transferred in a vacuum?

A by conduction and convection

B by convection and radiation

C by convection only

D by radiation only

34 A water wave passes point Y.

A student counts how many wave crests pass point Y in 30 seconds.

Using **only** this information, what can the student calculate?

A the amplitude of the wave

B the frequency of the wave

C the speed of the wave

D the wavelength of the wave

https://xtremepape.rs/

35

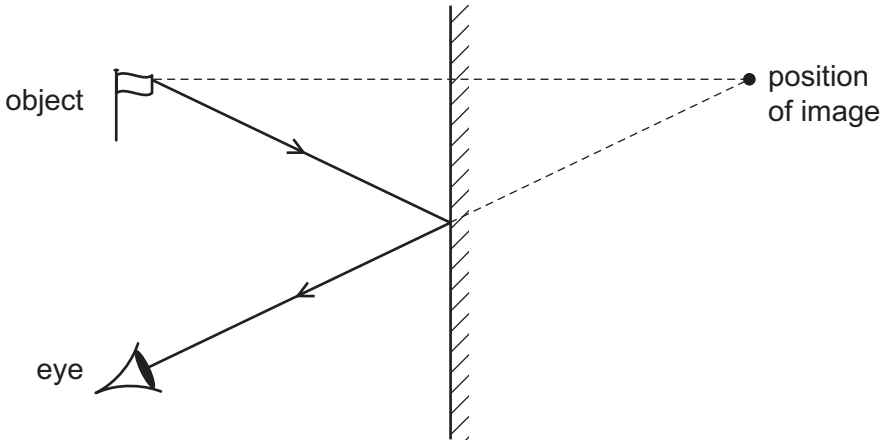

The image formed by a plane mirror is upright.

What are the other characteristics of the image?

	magnified (larger than the object)	virtual
A	no	no
B	no	yes
C	yes	no
D	yes	yes

https://xtremepape.rs/

36

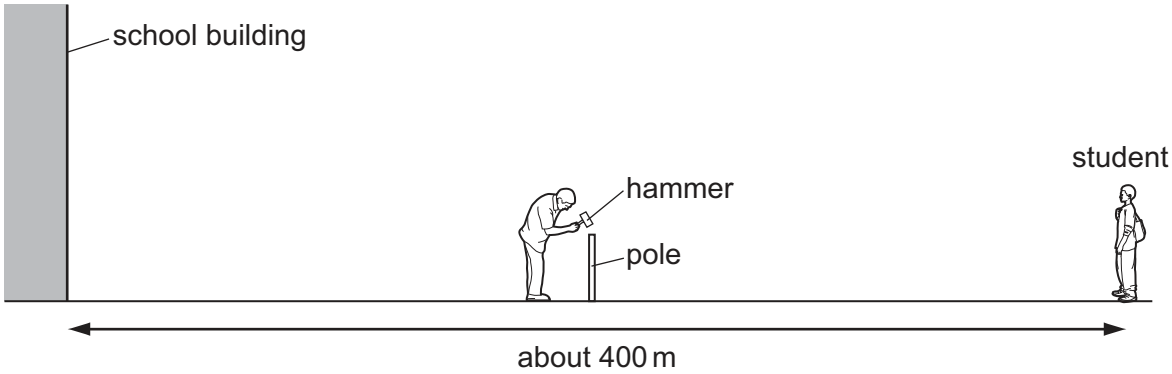

A sports field is next to a large school building. At the far side of the sports field, a student sees a groundsman hit a pole with a hammer.

After the hammer hits the pole, the student hears two bangs.

Why does the student hear two bangs?

	first bang caused by	second bang caused by
A	sound of hammer hitting pole	sound of pole hitting hammer
B	sound reaching the student's left ear	sound reaching the student's right ear
C	sound reaching student directly	sound reflected back from school building
D	sound due to an echo from school building	sound reaching student directly

37

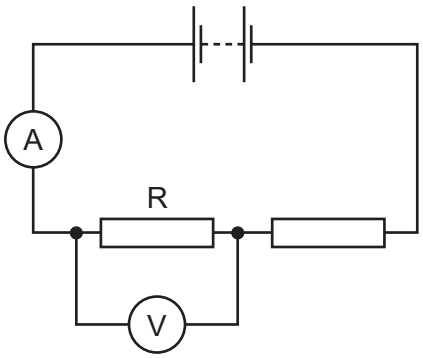

The circuit shows a battery connected to two resistors in series.

The reading on the ammeter is 2.0 A and the reading on the voltmeter is 8.0 V.

What is the resistance of resistor R?

A 0.25 Ω **B** 4.0 Ω **C** 10 Ω **D** 16 Ω

https://xtremepape.rs/

38 The cables in a circuit can safely carry a maximum current of 4 A.

A 3 A fuse and a 5 A fuse are available for protection.

What is the purpose of the fuse and which fuse is suitable?

	purpose	suitable fuse
A	to prevent cables overheating	3 A
B	to prevent cables overheating	5 A
C	to prevent electric shock	3 A
D	to prevent electric shock	5 A

39

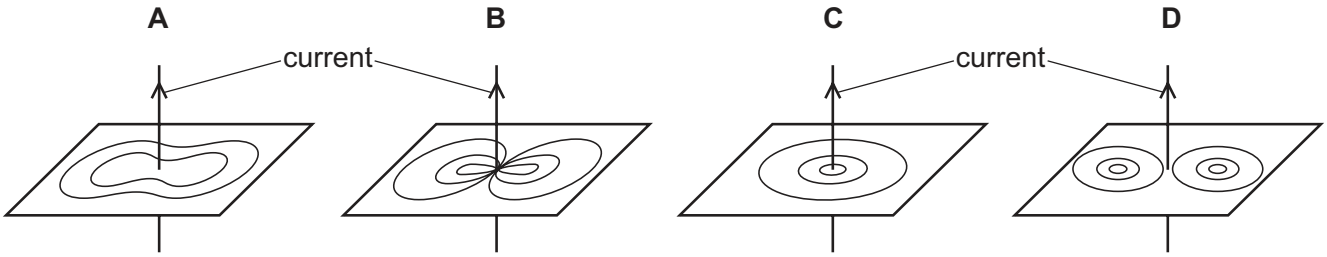

Which diagram shows the magnetic field pattern around a straight wire carrying a current?

40

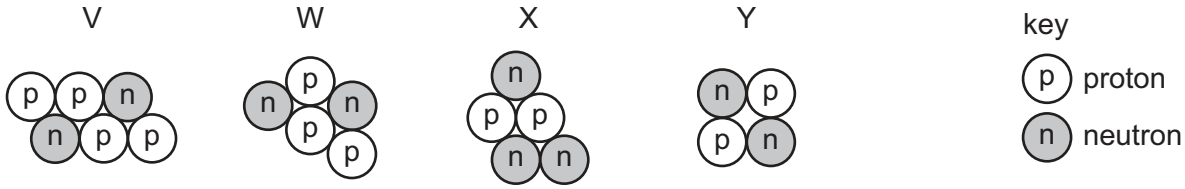

The diagrams represent the nuclei of four different atoms V, W, X and Y.

Which two diagrams represent isotopes of the same element?

A V and W **B** W and X **C** X and Y **D** Y and V

https://xtremepape.rs/

BLANK PAGE

https://xtremepape.rs/

BLANK PAGE

https://xtremepape.rs/

BLANK PAGE

Permission to reproduce items where third-party owned material protected by copyright is included has been sought and cleared where possible. Every reasonable effort has been made by the publisher (UCLES) to trace copyright holders, but if any items requiring clearance have unwittingly been included, the publisher will be pleased to make amends at the earliest possible opportunity.

To avoid the issue of disclosure of answer-related information to candidates, all copyright acknowledgements are reproduced online in the Cambridge International Examinations Copyright Acknowledgements Booklet. This is produced for each series of examinations and is freely available to download at www.cie.org.uk after the live examination series.

Cambridge International Examinations is part of the Cambridge Assessment Group. Cambridge Assessment is the brand name of University of Cambridge Local Examinations Syndicate (UCLES), which is itself a department of the University of Cambridge.

© UCLES 2016

https://xtremepape.rs/

The Periodic Table of Elements

Key

atomic number
atomic symbol
name
relative atomic mass

Group	I	II											III	IV	V	VI	VII	VIII
								1 H hydrogen 1										2 He helium 4
	3 Li lithium 7	4 Be beryllium 9											5 B boron 11	6 C carbon 12	7 N nitrogen 14	8 O oxygen 16	9 F fluorine 19	10 Ne neon 20
	11 Na sodium 23	12 Mg magnesium 24											13 Al aluminium 27	14 Si silicon 28	15 P phosphorus 31	16 S sulfur 32	17 Cl chlorine 35.5	18 Ar argon 40
	19 K potassium 39	20 Ca calcium 40	21 Sc scandium 45	22 Ti titanium 48	23 V vanadium 51	24 Cr chromium 52	25 Mn manganese 55	26 Fe iron 56	27 Co cobalt 59	28 Ni nickel 59	29 Cu copper 64	30 Zn zinc 65	31 Ga gallium 70	32 Ge germanium 73	33 As arsenic 75	34 Se selenium 79	35 Br bromine 80	36 Kr krypton 84
	37 Rb rubidium 85	38 Sr strontium 88	39 Y yttrium 89	40 Zr zirconium 91	41 Nb niobium 93	42 Mo molybdenum 96	43 Tc technetium –	44 Ru ruthenium 101	45 Rh rhodium 103	46 Pd palladium 106	47 Ag silver 108	48 Cd cadmium 112	49 In indium 115	50 Sn tin 119	51 Sb antimony 122	52 Te tellurium 128	53 I iodine 127	54 Xe xenon 131
	55 Cs caesium 133	56 Ba barium 137	57–71 lanthanoids	72 Hf hafnium 178	73 Ta tantalum 181	74 W tungsten 184	75 Re rhenium 186	76 Os osmium 190	77 Ir iridium 192	78 Pt platinum 195	79 Au gold 197	80 Hg mercury 201	81 Tl thallium 204	82 Pb lead 207	83 Bi bismuth 209	84 Po polonium –	85 At astatine –	86 Rn radon –
	87 Fr francium –	88 Ra radium –	89–103 actinoids	104 Rf rutherfordium –	105 Db dubnium –	106 Sg seaborgium –	107 Bh bohrium –	108 Hs hassium –	109 Mt meitnerium –	110 Ds darmstadtium –	111 Rg roentgenium –	112 Cn copernicium –		114 Fl flerovium –		116 Lv livermorium –		

lanthanoids	57 La lanthanum 139	58 Ce cerium 140	59 Pr praseodymium 141	60 Nd neodymium 144	61 Pm promethium –	62 Sm samarium 150	63 Eu europium 152	64 Gd gadolinium 157	65 Tb terbium 159	66 Dy dysprosium 163	67 Ho holmium 165	68 Er erbium 167	69 Tm thulium 169	70 Yb ytterbium 173	71 Lu lutetium 175
actinoids	89 Ac actinium –	90 Th thorium 232	91 Pa protactinium 231	92 U uranium 238	93 Np neptunium –	94 Pu plutonium –	95 Am americium –	96 Cm curium –	97 Bk berkelium –	98 Cf californium –	99 Es einsteinium –	100 Fm fermium –	101 Md mendelevium –	102 No nobelium –	103 Lr lawrencium –

The volume of one mole of any gas is 24 dm^3 at room temperature and pressure (r.t.p.)

© UCLES 2016

https://xtremepape.rs/